AB is the required line segment of length 4 cm.

Exercise-3

(According to NEP Guidelines)

(Understanding)

1. Measure the length of the given line segments with the help of a ruler.

(a)

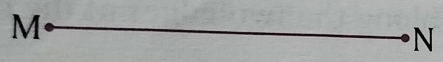

$\overline{MN}$ = 5 cm

(b)

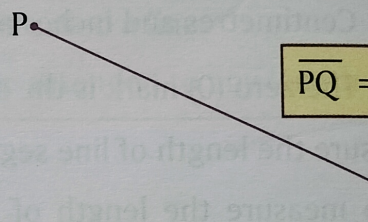

$\overline{PQ}$ = 6 cm

(c)

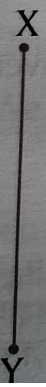

$\overline{XY}$ = 4 cm

(d)

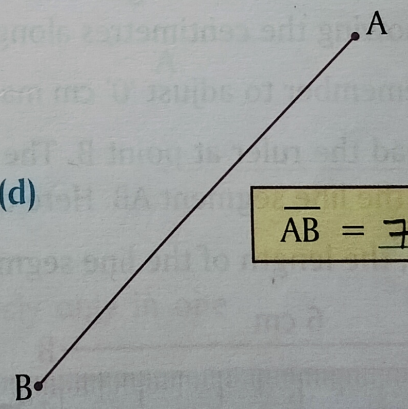

$\overline{AB}$ = 7 cm

Exercise-4

(According to NEP Guidelines)

(*Understanding*)

Identify open or closed figures from the following :

1. 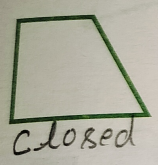
closed

2. 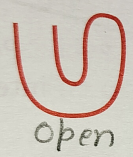
open

3. 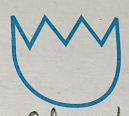
closed

4. 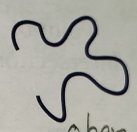
open

5. 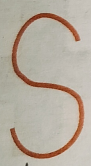
open

6. 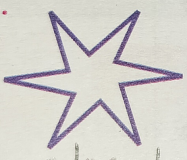
closed

7. 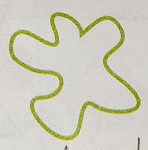
closed

8. 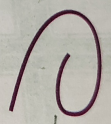
open

(Critical Thinking)

Puzzle

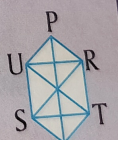

Vijay wants to move along the path as shown in the figure from point P to point Q, along the downward direction. How many different paths in downward direction?